Určování polohy těžiště - zadání

Určete polohu těžiště zadané rovinné soustavy těles.

1.

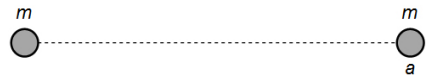

2.

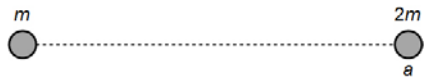

3.

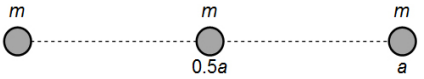

4.

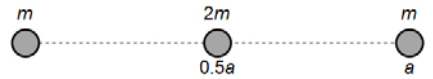

5.

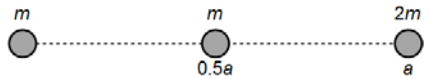

6.

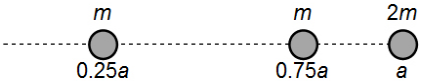

7.

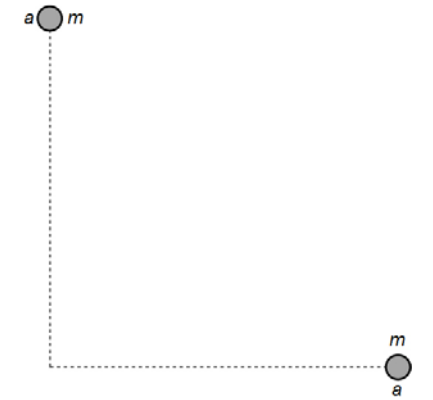

8.

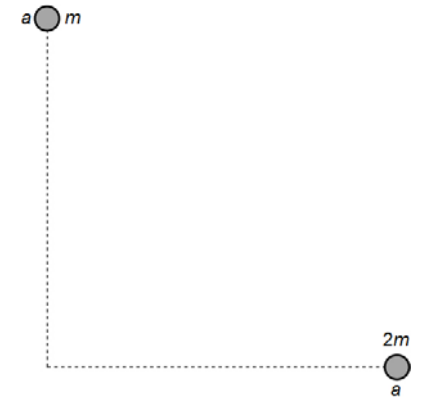

9.

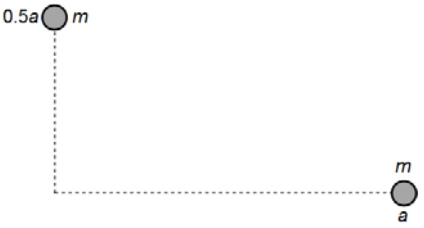

10.

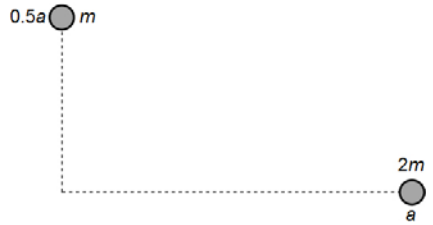

11.

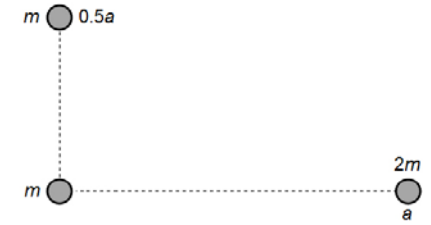

12.

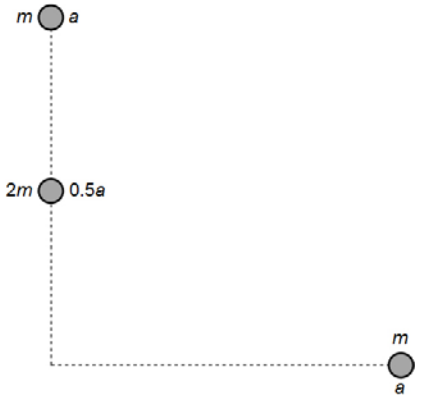